BAL BHARATI PUBLIC SCHOOL, PITAMPURA, DELHI – 110034

CLASS III SUBJECT- MATHEMATICS TERM 2 (2020 - 2021)

TOPIC-TIME

NAME - _____CLASS III/ SEC ____DATE –11/01/2021 - 15/01/2021

Learning outcomes: -

Each child will be able to-

- Read and write O'clock time.
- Read and write half past time.
- Read and write quarter past time.

O'Clock Time

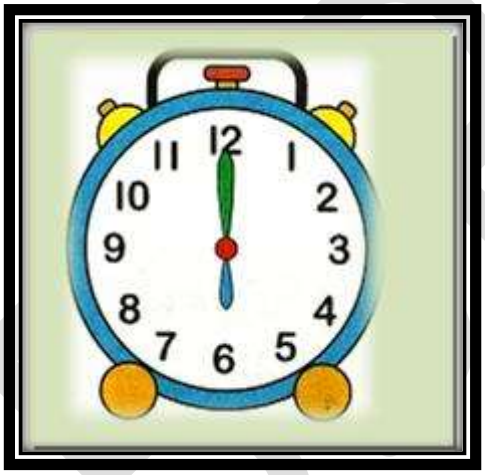

***The minute hand will be at 12.**

*** The hour hand will be at the number.**

Half Past Time

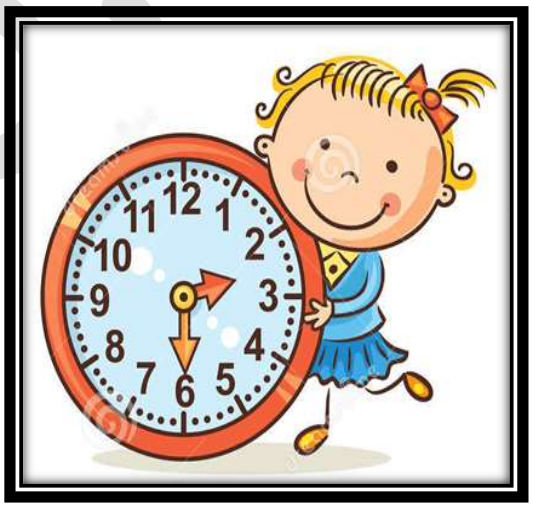

*** The minute hand will be at 6**

*** The minute hand will be between two consecutive numbers.**

Q1.

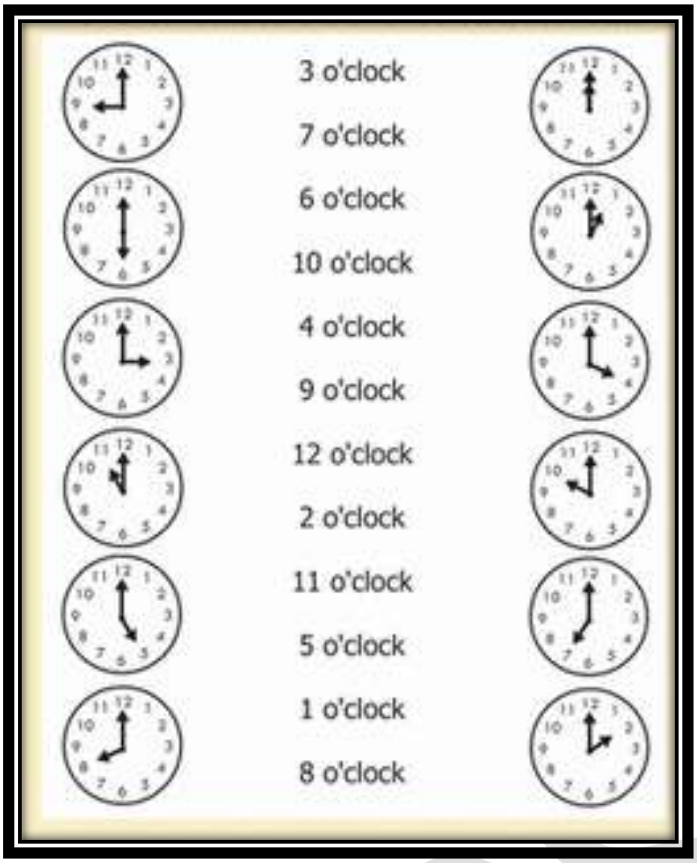

Match the following:

Q2.

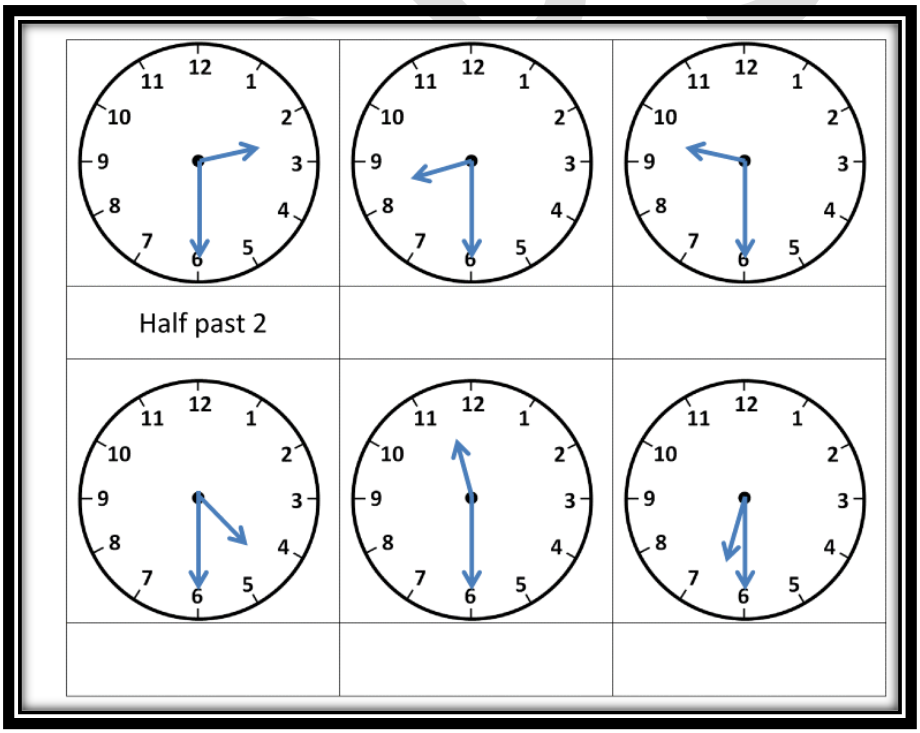

Write the time for the clocks given below:

Q3.

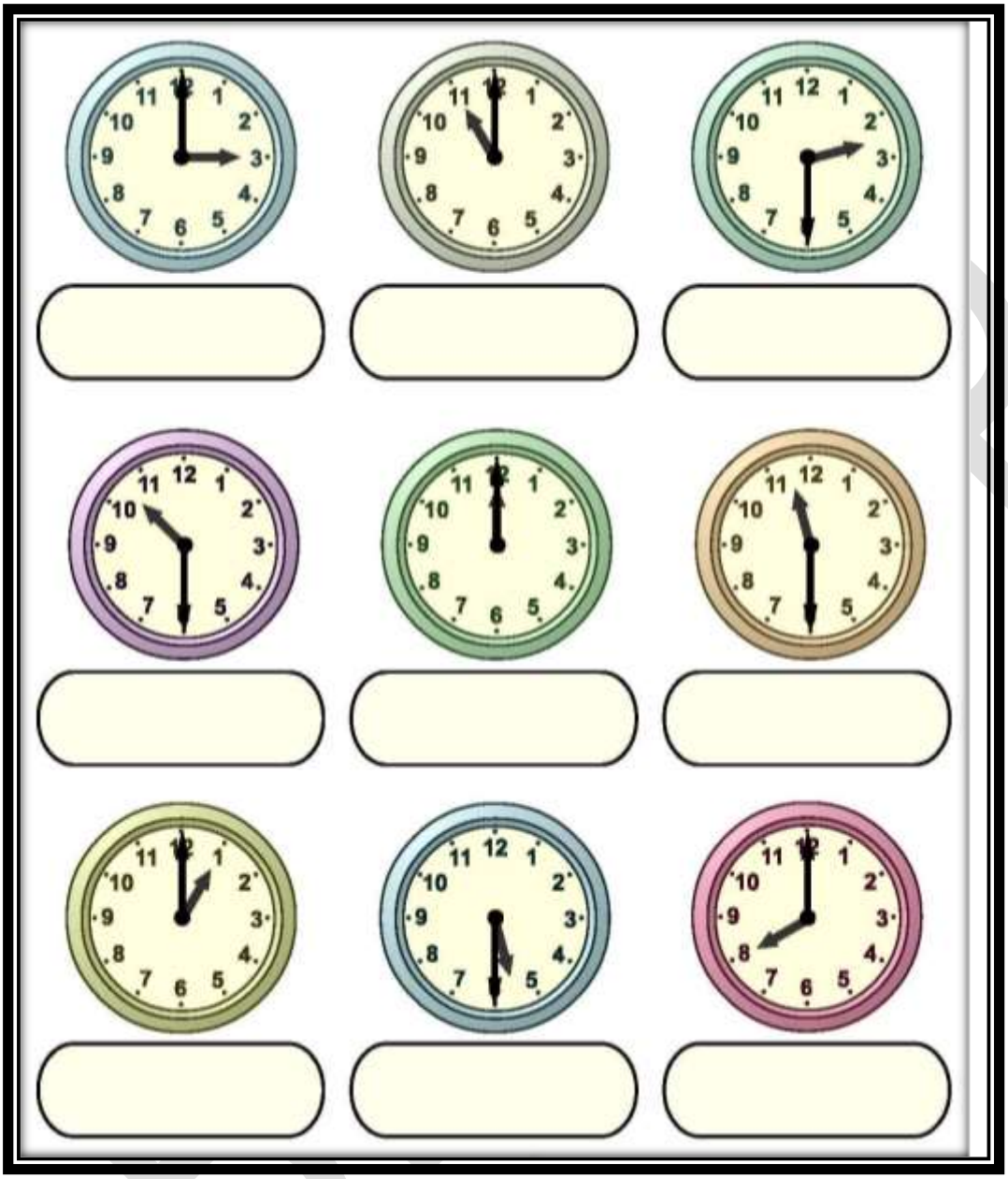

Write the time for the given clocks in both words as well as figure:

Quarter Past time

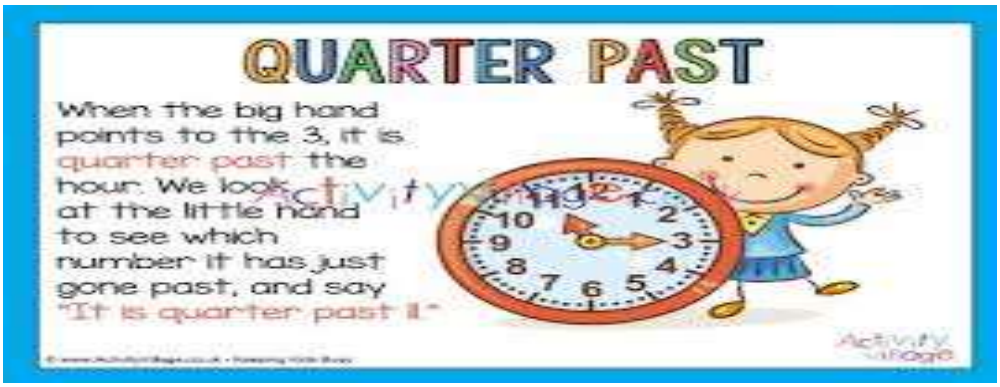

Q4.

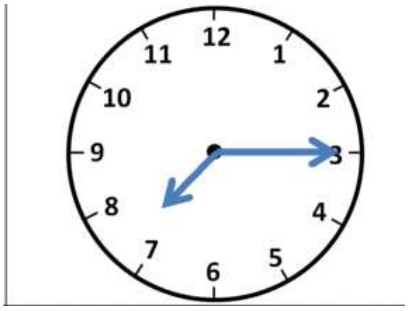

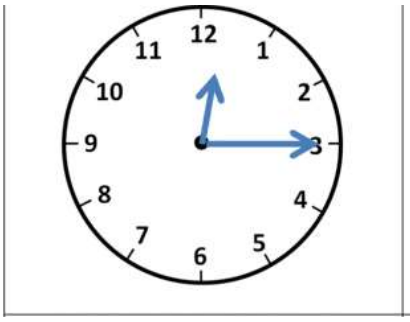

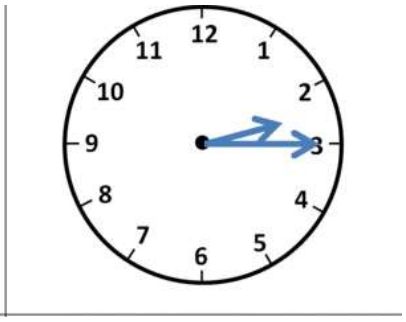

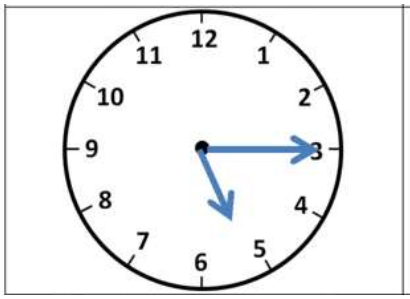

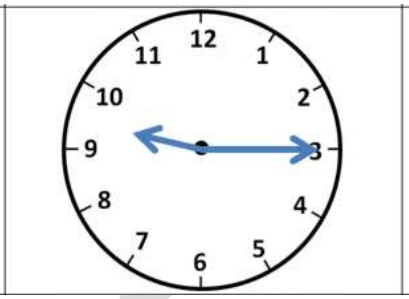

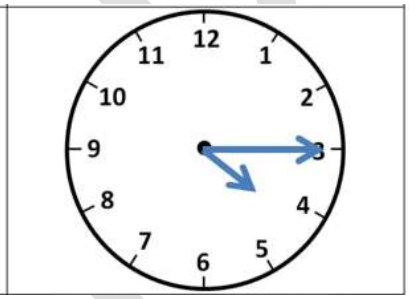

Write the time in figure and words:

Q5.

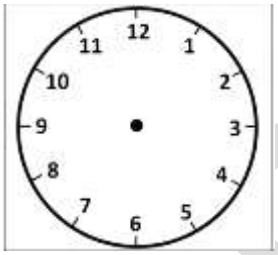

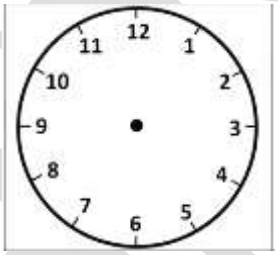

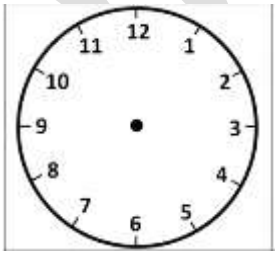

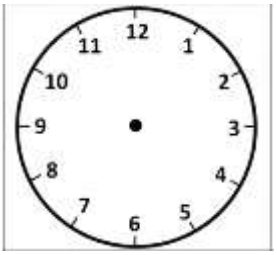

Draw hands of the clocks for the time given below:

6: 30 **4:00** **Half past 9** **12 O'clock**

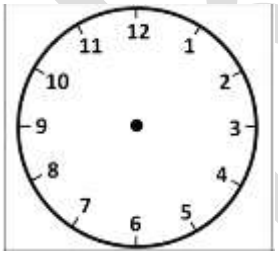
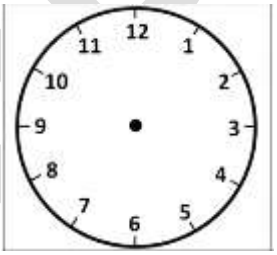
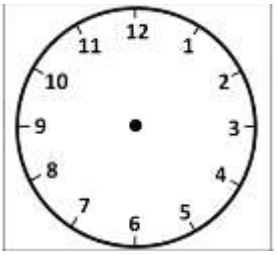
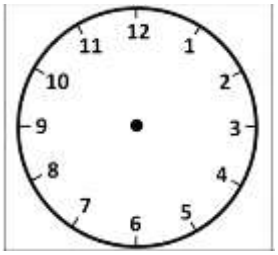

Quarter past 7 **6:15** **Quarter Past 9** **10:15**

Links for the better understanding of the topic:

https://youtu.be/NcIGVn1iAHY

https://youtu.be/XvrPpRMsQm4