**BAL BHARATI PUBLIC SCHOOL, PITAMPURA, DELHI – 110034**
**WEEKEND ACTIVITIES**

**Class – VI**

**SUBJECT: ART**

## Topic – Study an Indian Artist

Make a Project on Veteran Artists of India.
**Copy one work of any of the three artists:**

1. **Nandalal Bose**
2. **Amrita Sher-Gil**
3. **M. F. Husain**

**Material Required:**

- Art file or A 4 Cartridge Sheet
- Pencil
- Eraser
- Colour Pencils or Oil Pastels

**STEP 1**: Write in brief about the life of all the three artists, the period they belong to and what are the unique features of their art work or art style.

You may take reference from the internet.

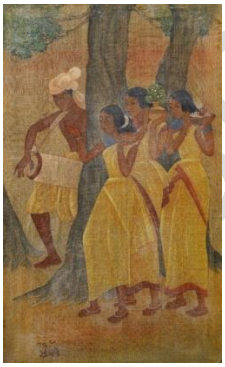

*Nandalal Bose*

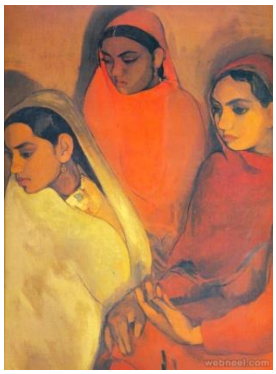

*Amrita Sher - Gil*

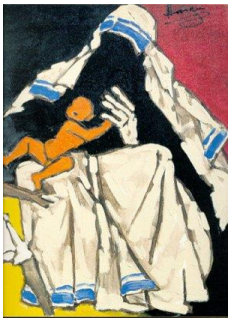

*M. F. Husain*

BPS, PITAMPURA

# SUBJECT: MEAL PLANNING

**TOPIC:-** Roti Wraps

An innovative way to eat leftover rotis as a nutritious and delicious snack

**Material required:-**

- Rotis…….3-4
- Pizza Pasta sauce/Ketchup……..3Tbsp
- Hung Curd……3Tbsp
- Chopped Salad vegetables ……...1cup
- Vinegar/ Lemon juice……1/2 tsp
- Cubed Paneer/ boiled potato……1/2 cup
- Salt, pepper, oregano, chilli flakes…to taste
- Processed Cheese……..2 cubes

**STEP 1:-** Take a bowl and mix chopped salad vegetables with salt,pepper and some vinegar or lemon juice.

**STEP 2:-** Take another bowl and mix cubed paneer and/ or boiled potato with a dressing of hung curd, salt, pepper and herbs of your choice.

**STEP 3:-** Take a roti and smear a tablespoon of available sauce or ketchup on it.

**STEP 4:-** Lay a portion of salad vegetables on one half of the roti base prepared. Put a layer of paneer- potato filling over this and top it with some grated cheese. Wrap the other half over it.

**STEP5:-** Toast this roti wrap in an equity toaster.

Serve hot with dip of your choice and may be some wafers to add that crunch.

Happy Cooking!

**TOPIC:- Baked Yogurt**

A delectable baked delight for all age groups

**Material required:-**

- Thick curd……1 cup
- Fresh cream/malai……1 cup
- Condensed milk……3/4 cup
- Vanilla essence……..1 tsp
- Orange zest……..2 tsp
  Or Orange flakes……1/3 cup

**STEP 1:-** Take a bowl and mix all the ingredients in it.

**STEP 2:-** Take some shallow earthen katoris if available else pour the prepared mixture in paper cups/ baking bowls and place these in a tray with a little water. Bake in the centre of a preheated oven at 160 degrees centigrade for 12-15 min. Take it out when it is set.

**STEP 3:-** Cool completely for an hour in a refrigerator.

BBPS, PITAMPURA

Serve garnished with some nuts of your choice. You may use any seasonal fruit to prepare baked yogurt. Happy cooking!

## SUBJECT: MENTAL ABILITY

1. Identify the rule and find the missing number in place of the question mark.

| | | |
|---|---|---|
| 5 | 11 | 96 |
| 9 | 13 | 88 |
| 8 | 17 | ? |

a) 225 b) 165 c) 185 d) 250

2.

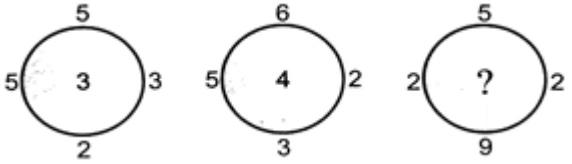

Direction: Find the number which replaces the question mark.

a) 24 b) 25 c) 23 d) 31

**Direction: Find the number which replaces the question mark**

3.

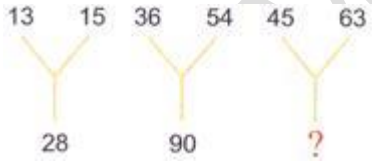


**Insert the missing number.**

a) 18 b) 90 c) 108 d) 28

4. Which two signs are to be interchanged to make the equation below true? 3-9x27+9-3=15

a) + and - b) x and + c) x and ÷ d) – and ÷

5. If '+' means 'x', '-' means '÷', '÷' means '+' and 'x' means '- ', then what will be the value of 16÷64-4x4+3?

a) 20 b) 15.12 c) 52 d) 12

6. If the signs ÷ and + and the digits 6 and 3 are interchanged, then which one of the equations will be correct?

a) 3 + 6 ÷ 2 = 5 b) 6 ÷ 3 + 2 = 8 c) 3 + 6 ÷ 5 = 7 d) 3 ÷ 6 + 1 = 6

7.

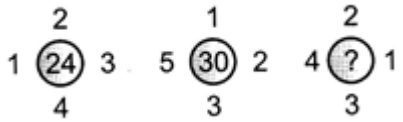

Which number will replace the question mark?

a) 64 b) 39 c) 24 d) 26

8. Which option is a form of vegetable? (the options are jumbled up)

a) OTRNH b) PRECOP c) OPTTAO d) ONMSTRE.

9. Find the odd one out

a) U b) O c) P d) I

**10. Read the information carefully and answer questions given below :-**

Ravi and Kunal are good in Hockey and Volleyball . Sachin and Ravi are good in Hockey and Baseball . Gaurav and Kunal are good in Cricket and Volleyball. Sachin , Gaurav and Michael are good in Football and Baseball.

Q10 : Who is good in Hockey , Cricket and Volleyball ?

(a) Sachin (b) Kunal (c) Ravi (d) Gaurav

Q10 : Who is good in four games ?

(a) Sachin (b) Kunal (c) Ravi (d) Gaurav

Q10:: Who is good in Baseball, Volleyball and Hockey ?

(a) Sachin (b) Kunal (c) Ravi (d) can't say

Q11:

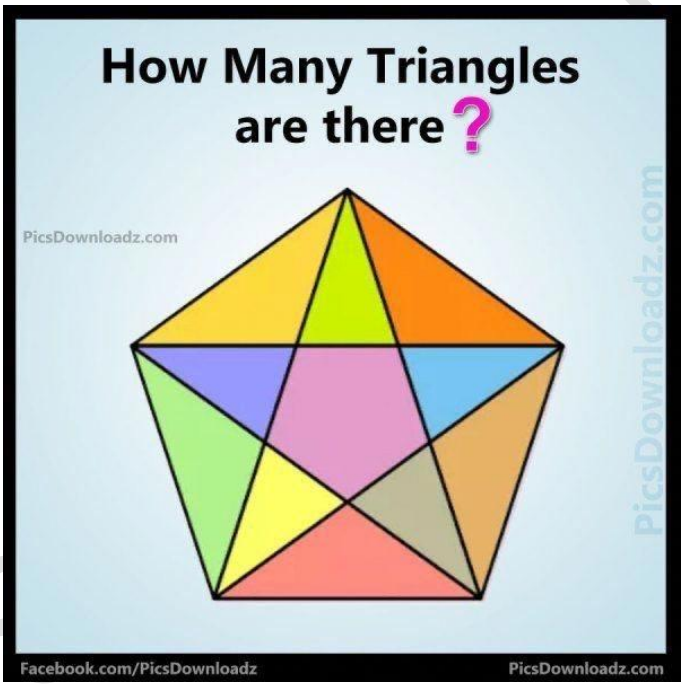

Calculate the number of triangles in the given figure

12.

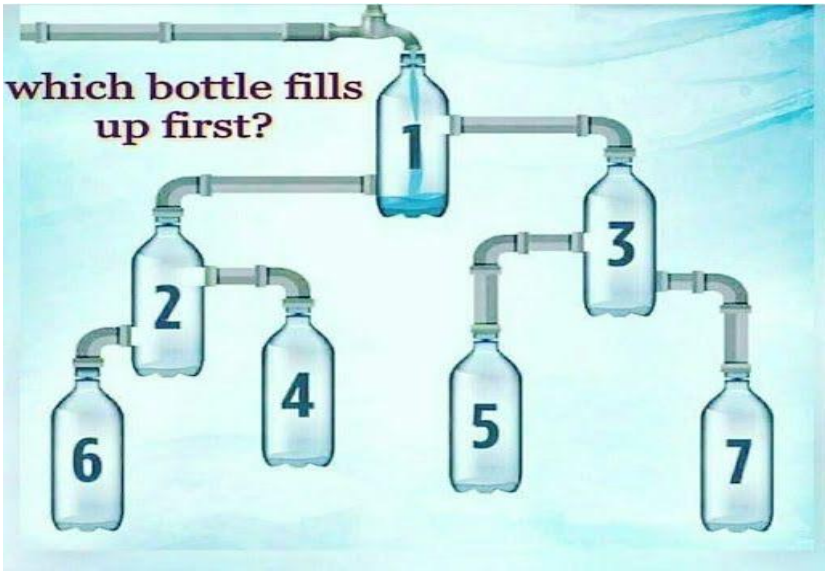

Observe the given image carefully and determine which bottle will get filled up first :-

13.

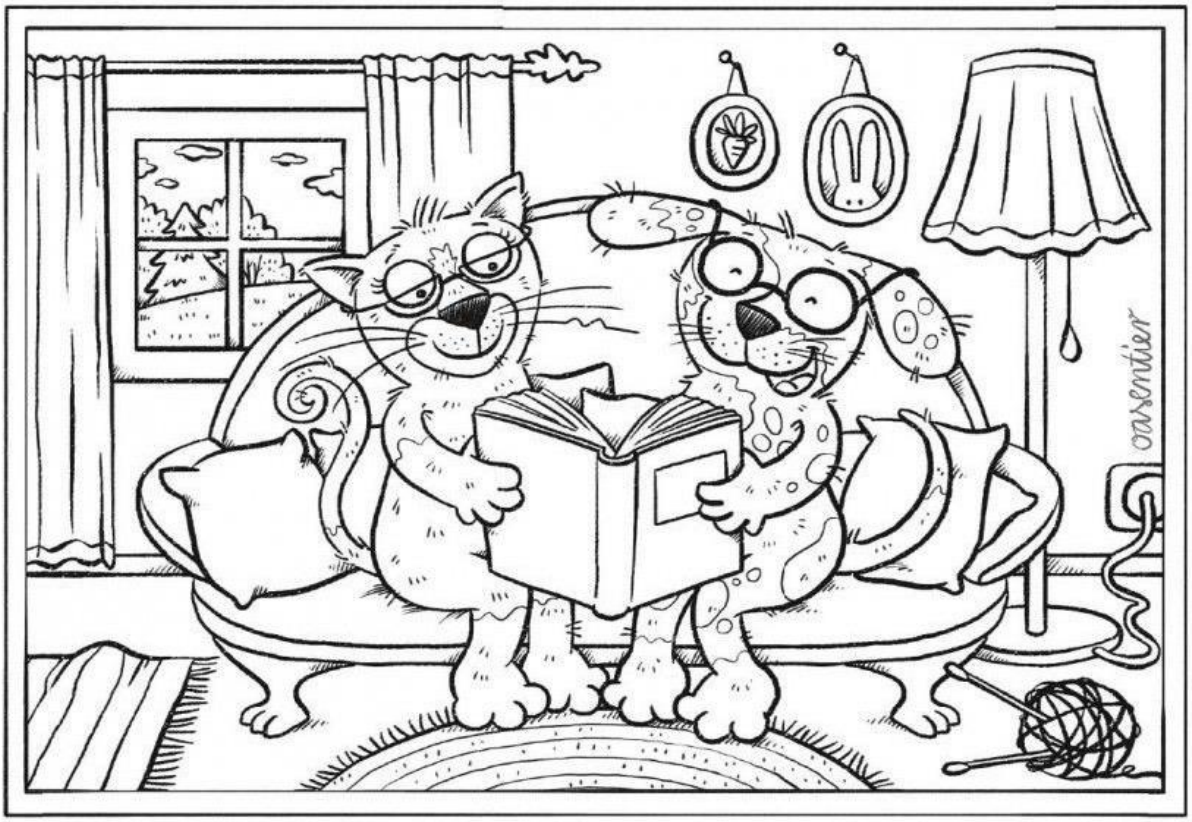

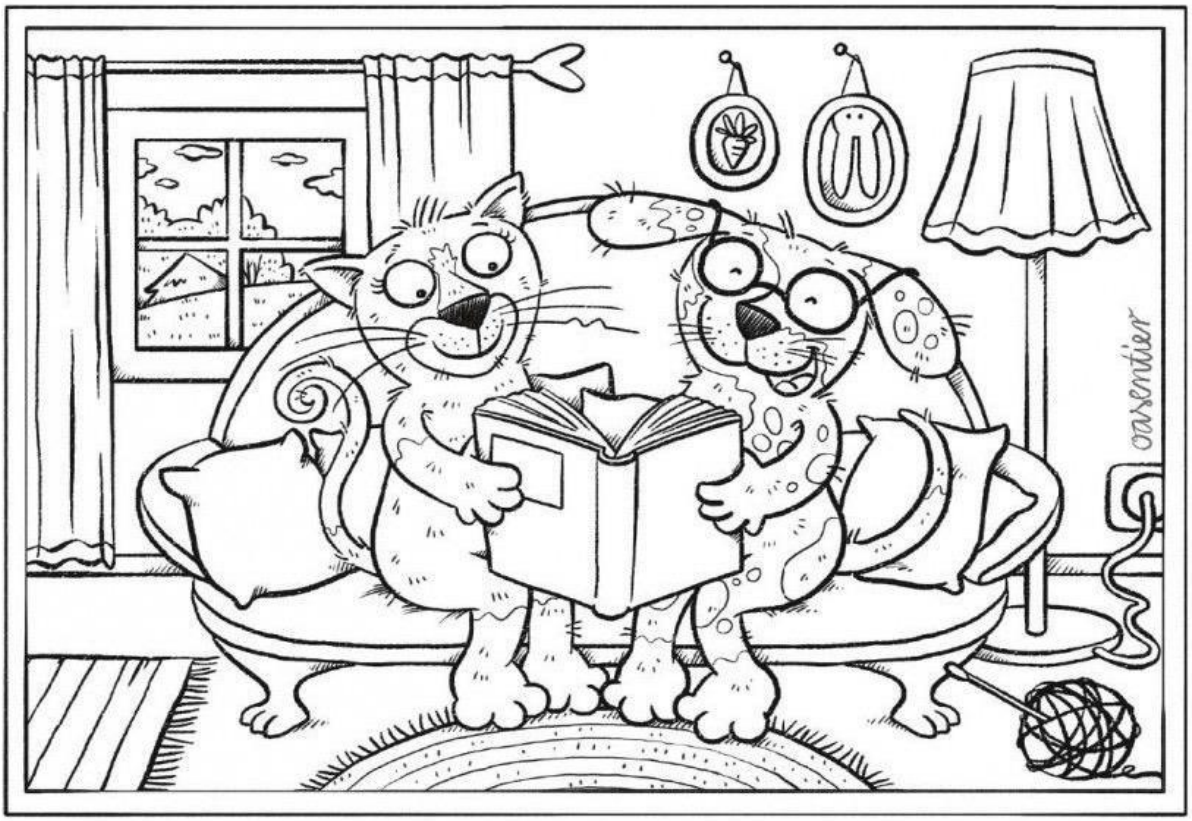

Spot the differences in the given image:-

(cc) BY-NC-ND www.illustratorenfuerfluechtlinge.de - Fiktional Carola Giese . www.oasentier.com

14..

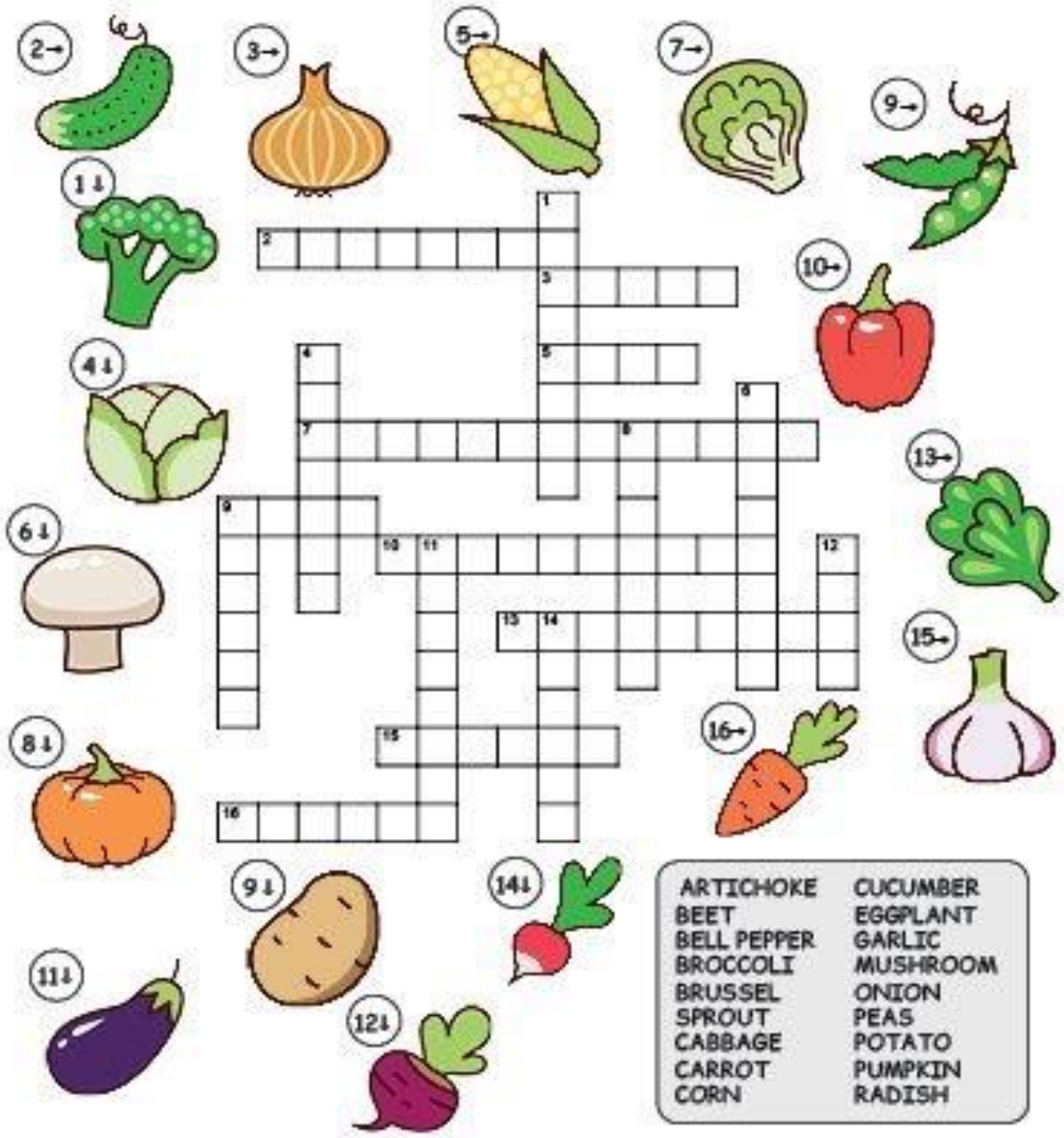

Complete the given crossword:-

Name: _____ Date: _____

# Vegetables Crossword

DIRECTIONS: Fill in the crossword puzzle grid with the name of each vegetable following the numbers and direction indicated. Use the word bank if you get stuck.

| | |
|---|---|
| ARTICHOKE | CUCUMBER |
| BEET | EGGPLANT |
| BELL PEPPER | GARLIC |
| BROCCOLI | MUSHROOM |
| BRUSSEL SPROUT | ONION |
| CABBAGE | PEAS |
| CARROT | POTATO |
| CORN | PUMPKIN |
| | RADISH |

© 2018 puzzles-to-print.com