BAL BHARATI PUBLIC SCHOOL, PITAMPURA, DELHI – 110034

Class-3
Mathematics Worksheet No. I

TOPIC: NUMBER PATTERN.

(1)

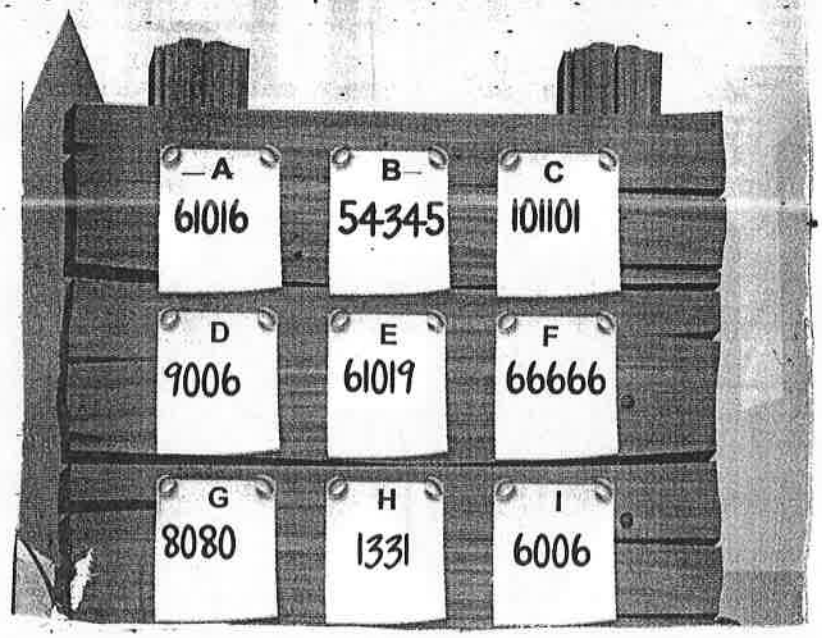

Which numbers remain the same even when you read them upside down?

(2) Find the pattern and fill in the missing numbers.

A.	6	12	18	24	30	36
B.	-8	20	32			
C.	20	19	17	14		
D.	12	13	15	18		
E.	27	37	32	42		
F.	7	8	11	16		

③

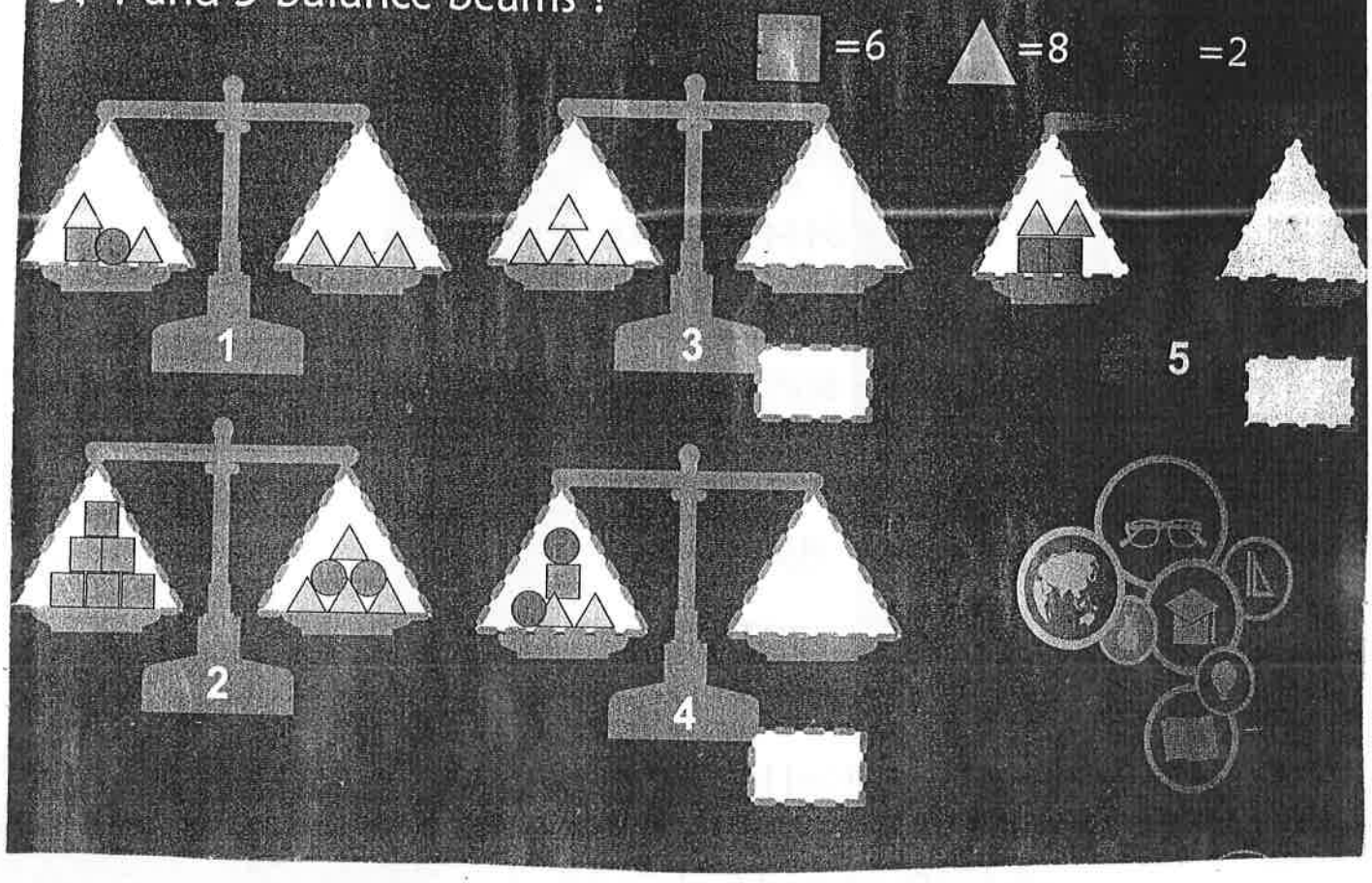

Each shape has a value. Beam balance 1 and 2 are in perfect balance. How many circles are needed to balance 3, 4 and 5 balance beams ?

④ Count by **hundreds.**

A.	131	____	____	431	____
B.	____	____	872	____	1072
C.	1156	____	____	____	1556
D.	____	____	____	1913	____

BAL BHARATI PUBLIC SCHOOL, PITAMPURA, DELHI – 110034

Class- 3

Mathematics Worksheet No. II

RUNNING ON THE BEACH

TOPIC : MEASUREMENT

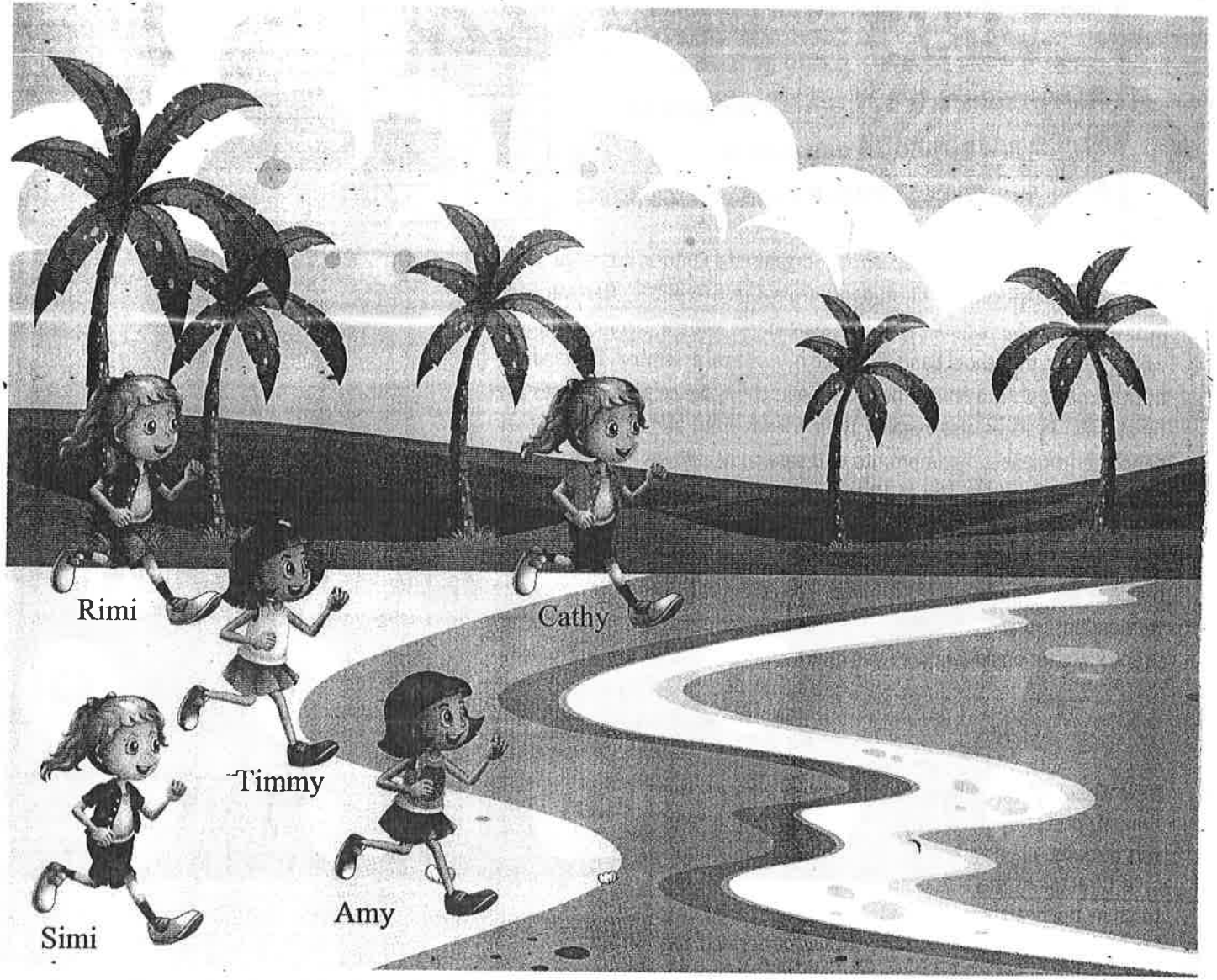

Amy, Simi, Cathy, Rimi and Timmy have gone to the beach to run. They decide to note down the distance each one of them can cover in 5 minutes.

NAME	DISTANCE COVERED
Amy	900m
Simi	807m
Cathy	1km
Rimi	765m
Timmy	812m

Activity

1. Arrange the distance covered by them in descending order:

_____ _____ _____ _____ _____

(2) **Solve the following sums and encircle the correct answer YES or NO.**

- Jeevan subtracts 53 from 84 and gets 31. Yes No
- Megha adds 75 and 76 and gets 251. Yes No
- Naresh subtracts 17 from 99 and gets 52. Yes No
- Kanika adds 0 and 76 and gets 0. Yes No
- Ankit subtracts 42 from 85 and gets 43. Yes No

(3) A. Do you see a pattern? Fill in the blanks with the correct number to complete the pattern.

1	4	7	11			22
2	12	23			48	62
3	7	10	14			35

(4) Count by **thousands.**

A.	7742	____	____	10742	____
B.	____	41891	42891	____	____
C.	33220	____	____	____	37220
D.	____	____	____	99633	____

BAL BHARATI PUBLIC SCHOOL, PITAMPURA, DELHI – 110034

Class-3

TOPIC: TIME

Mathematics Worksheet No. III

(1)

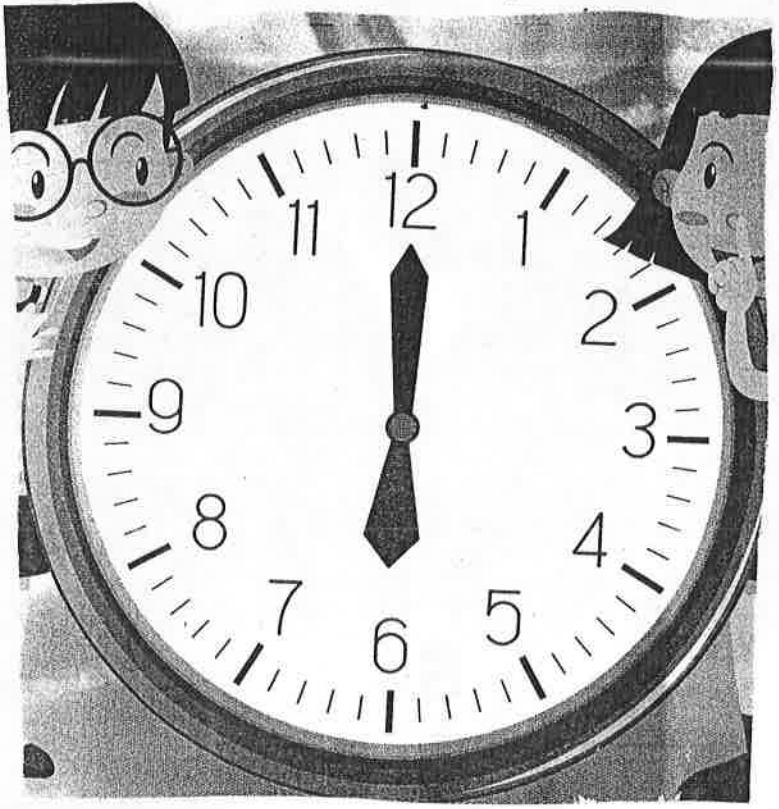

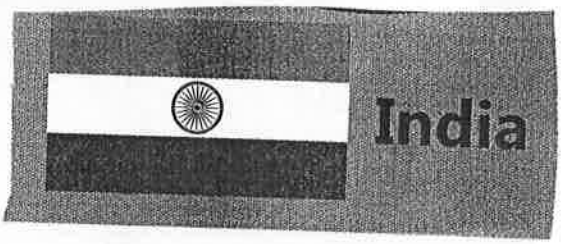

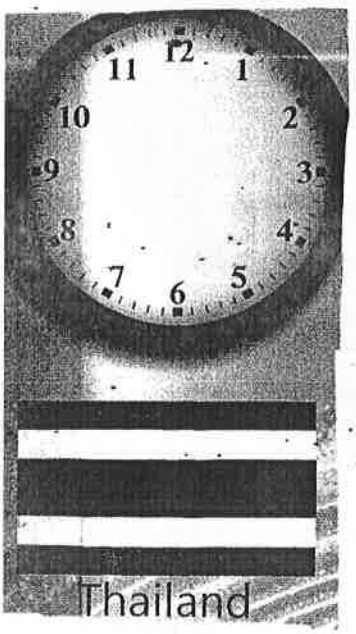

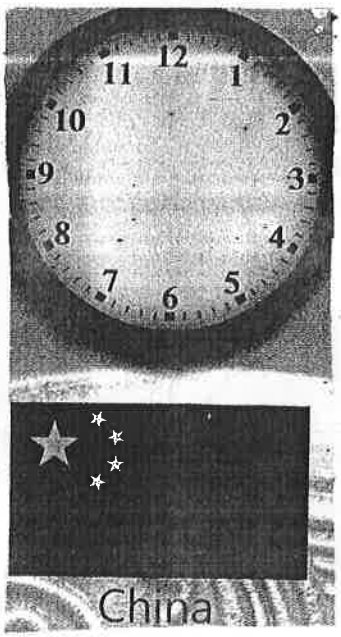

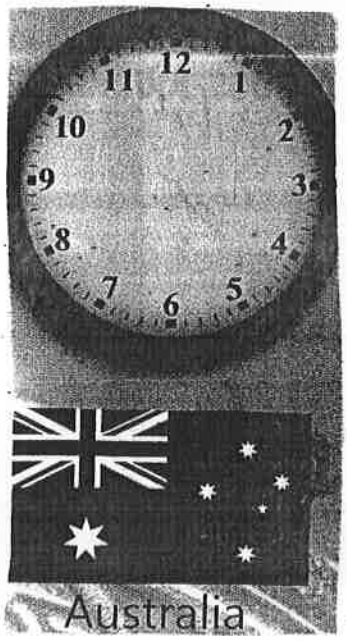

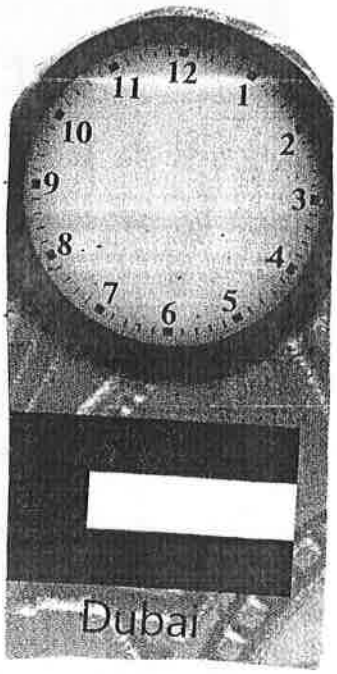

Let us find out the time in different countries. Draw the needle on the clocks appropriate to that country when it is 6pm in India. The time difference of the countries is given below:

1. **Thailand is 1hr 30 min ahead of India**
2. **China is 1hr ahead of Thailand**
3. **Australia is 3hr ahead of China**
4. **Dubai is 1hr 30 min behind India**

②

SWIRLING IN SPACE

Add all the numbers given in the swirl and write the total on the moon.

1 + 2 + 3 + 4 + 5 + 6 + 7 + 8 + 9 + 10 + 11 + 12 + 13 + 14 + 15 + 16 + 17 + 18 + 19 + 20 + 21 + 22 + 23 + 24 + 25 + 26 + 27 + 28 + 29 + 30 + 31 + 32 + 33 + 34 + 35 + 36 + 37 + 38 + 39 + 40 + 41 + 42 + 43 + 44 + 45 + 46 + 47 + 48 + 49 + 50

Moon

Bal Bharati Public School

Class -3

Worksheet- Addition and Subtraction No. IV

Name _____ **Class & Sec.** _____

TOPIC : MONEY

Let's go shopping!

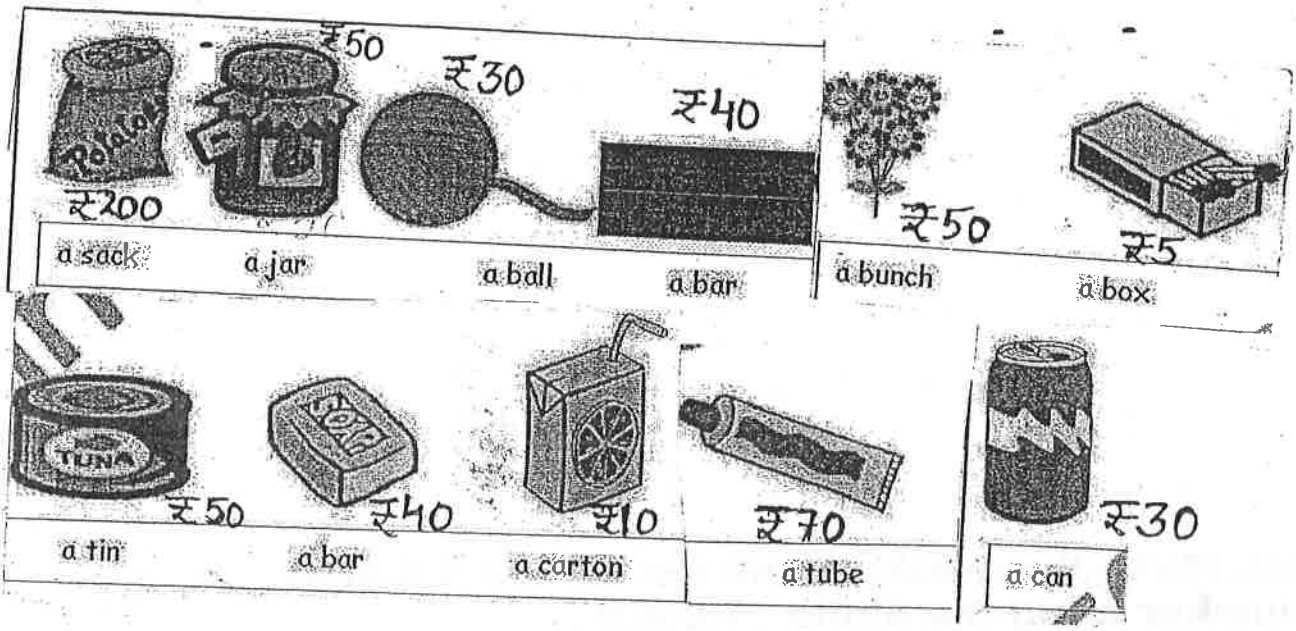

Siya's mother gave her a list of items to be purchased from XYZ grocery shop together with ₹1000. Help Siya to find out the total money to be paid and money left with her.

Items Purchased **Cost**

Total money Siya had- _____

Money Siya paid- _____

Money left with Siya - _____

Q2. 2670 cars can be parked in a parking lot. On Monday morning, 947 cars were parked there. How many more cars can be parked there?

Q3. Make the greatest and the smallest 4 digit number using the digits : 7,0,4,9 .
Also find the sum and the difference of the numbers formed .

BAL BHARATI PUBLIC SCHOOL, PITAMPURA, DELHI – 34

CLASS-III MATHEMATICS WORKSHEET No. V

TOPIC: SHAPES

Competency: Ability to Compute

1.

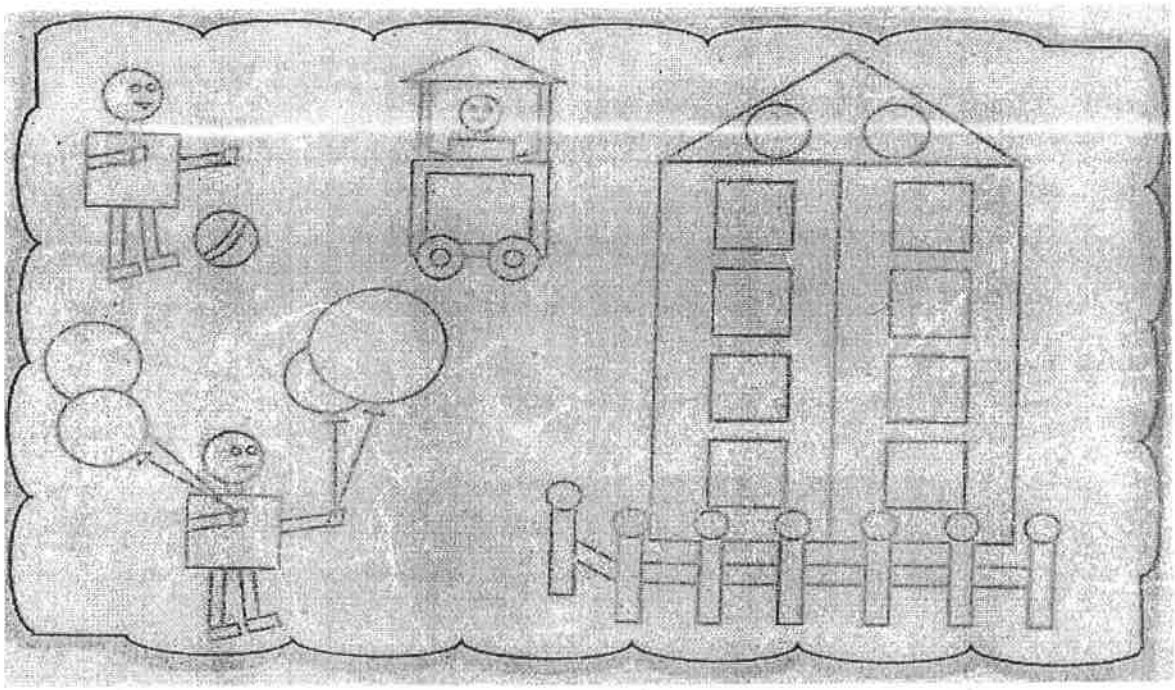

Count the number of squares, rectangles, triangles and circles in the following picture.

Number of □ = _____

Number of ○ = _____

Number of △ = _____

Number of ▭ = _____

Teacher's Signature **Parent's signature**

Date_____

Competency: Problem Solving Ability

1.

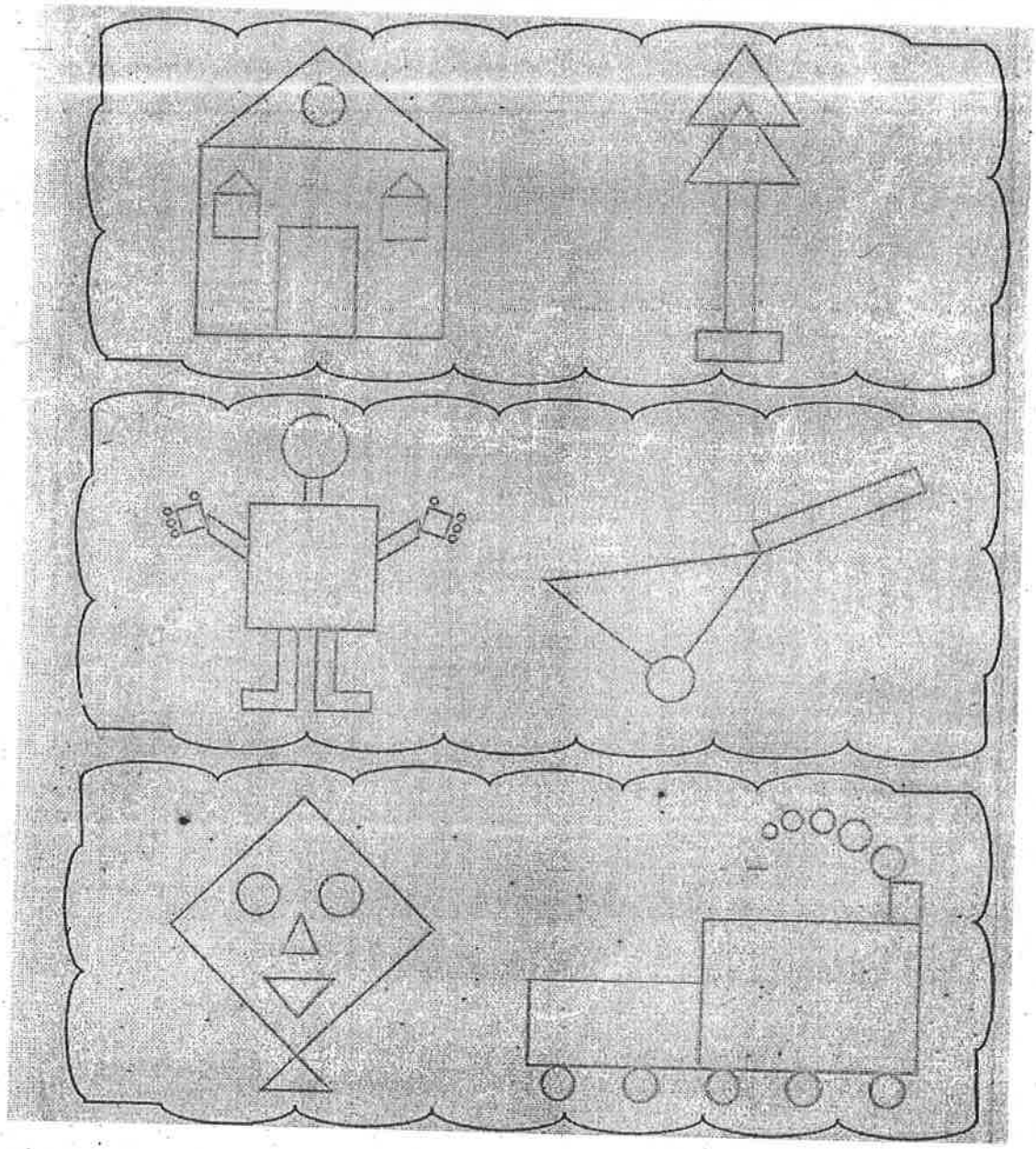

Colour the Squares_Red, Circles_Blue, Rectangles_Yellow and Triangles_Green in the pictures below.

Teacher's Signature

Parent's Signature

बाल भारती पब्लिक स्कूल पीतम पुरा
ब्रिज कोर्स - कक्षा तीसरी
(संज्ञा) क्रमांक संख्या - (1)

किसी व्यक्ति, वस्तु, स्थान तथा भाव का बोध कराने वाले शब्द को संज्ञा कहते हैं।

व्यक्ति - राम, लड़का, श्रीकृष्ण।
वस्तु - किताब, पैन, हॉकी।
स्थान - दिल्ली, आगरा, स्कूल।
भाव - मिठास, सुंदरता, लंबाई।

प्र०। उचित संज्ञा शब्दों से रिक्त स्थान भरिए।
क. _____ जंगल का राजा कहलाता है।
ख. ताजमहल _____ में है।
ग. मेरा _____ टूट गया।
घ. _____ मीठा गाती है।
ङ _____ भारत का राष्ट्रीय पक्षी है।
च. _____ में बच्चे पढ़ते हैं।
छ. वह _____ है।
ज. _____ हमारे देश के राष्ट्रपिता हैं।

नाम, वस्तु हो या स्थान,
या हो सुख-दुःख का ज्ञान।
'व्यक्ति', 'जाति' और 'भाव' विचार,
संज्ञा के ये तीन प्रकार।

वचन

शब्द के जिस रूप से किसी व्यक्ति, वस्तु या स्थान की संख्या का बोध हो, उसे वचन कहते हैं।

वचन

एकवचन

शब्द के जिस रूप से उसकी एक संख्या का बोध हो।

बहुवचन

शब्द के जिस रूप से उसकी एक से अधिक संख्या का बोध हो।

प्र०. वचन बदलो।

1. कलम -
2. बच्चा -
3. बहन -
4. आँख -
5. पुस्तक -
6. चूहा -
7. लड़का -
8. पंखा -
9. केला -
10. ताला -
11. चुहिया -
12. बुढ़िया -
13. मछली -
14. कापी -
15. तितली -
16. गुड़िया -
17. पाठशाला -
18. माला -
19. जाति -
20. रानी -

बाल भारती पब्लिक स्कूल पीतमपुरा

ब्रिज कोर्स - कक्षा तीसरी

(विशेषण) क्रमांक संख्या - 2

कौन है कैसा, और कितना जो बतलाए
विशेषण शब्द वह कहलाए। जैसे -

काला, मोटा, अच्छा, दानी
पचास, पाँच किलो, चार मीटर

प्र० 1. नीचे दिए गए वाक्यों में से विशेषण शब्दों पर गोला लगाएँ -

(क) मोटा आदमी स्वस्थ नहीं रहता।

(ख) रोमा की जापानी गुड़िया नाच रही है।

(ग) मोहित ने गर्म दूध पिया।

(घ) रोहित ने नई साइकिल खरीदी।

(ङ) रंग - बिरंगी तितलियाँ उड़ रही हैं।

प्र० 2. मिलान कीजिए -

(क) काली	1. फ्रॉक
(ख) गुलाबी	2. शरबत
(ग) ठंडा	3. कोयल

(लिंग)

जिन संज्ञा शब्दों से पुरुष जाति या स्त्री जाति का बोध होता है, उसे लिंग कहते हैं।

लिंग

पुल्लिंग

पुरुष जाति का बोध कराने वाले शब्दों को पुल्लिंग कहते हैं।

स्त्रीलिंग

स्त्रीजाति का बोध कराने वाले शब्दों को स्त्रीलिंग कहते हैं।

प्र० 1. लिंग बदलो –

1. चूहा – _____
2. आदमी – _____
3. बालक – _____
4. लड़का – _____
5. मामा – _____
6. बेटा – _____
7. पिता – _____
8. शेर – _____
9. मोर – _____
10. माली – _____
11. सुनार – _____
12. पुत्र – _____
13. चाचा – _____
14. घोड़ा – _____
15. सुनार – _____
16. गायक – _____
17. पति – _____
18. भाई – _____
19. नौकर – _____
20. पुरुष – _____

बाल भारती पब्लिक स्कूल, पीतम पुरा
ब्रिज कोर्स - कक्षा तीसरी क्रमांक संज्ञा - (3)
भाषा व व्याकरण तथा मात्रा ज्ञान

भाषा - अपनी बात दूसरों को समझाने और दूसरों की बात समझने का साधन भाषा कहलाए।

भाषा के दो मुख्य रूप हैं -
1. मौखिक भाषा (बोलने वाली)
2. लिखित भाषा (लिखने वाली)

व्याकरण - भाषा को शुद्ध रूप से बोलना, पढ़ना और लिखना सिखाए।

भारत के अलग - अलग भागों में अलग-अलग भाषाएँ बोली जाती हैं।
जैसे - केरल में मलयालम बोली जाती है।
पंजाब में पंजाबी बोली जाती है।
जम्मू और कश्मीर में कश्मीरी बोली जाती है।
हिंदी हमारे देश की राष्ट्रभाषा है।
यह पूरे देश में बोली और समझी जाती है।

अब आपकी बारी-

क. खाली स्थान भरिए-

1. _____ हमारी राष्ट्रभाषा है।

2. भाषा के _____ रूप होते हैं।

3. फोन पर बात करना भाषा का _____ रूप है।

4. _____ भाषा को शुद्ध रूप से पढ़ना, बोलना तथा लिखना सिखाता है।

5. भारत में _____ भाषाएँ बोली जाती हैं।

ख. मिलान कीजिए-

केरल	महाराष्ट्र
पंजाब	गुजराती
राजस्थान	पंजाबी
मराठी	मलयालम
गुजरात	राजस्थानी

ग. उचित मात्रा लगाकर शब्द बनाइए-

पस्तक	फल
मदान	खना
छत्र	खड़की
पथा	दरवजा
कआ	करसी

बाल भारती पब्लिक स्कूल, पीतमपुरा
ब्रिज कोर्स - कक्षा तीसरी
विषय - क्रिया क्रमांक संज्ञा - (4)

काम का करना या होना जो बतलाएँ
ऐसे शब्द क्रिया कहलाएँ

जैसे :- पढ़ना, खेलना, गाना, सोना आदि।

प्र०) निम्नलिखित वाक्यों में से क्रिया शब्द रेखांकित करें-

क) नानी बच्चों को कहानी सुनाती है।

ख) मोर नाच रहा है।

ग) माधव सो रहा है।

घ) दादाजी अखबार पढ़ रहे हैं।

ङ) बादल गरज रहे हैं।

च) मीना साइकिल चला रही है।

छ) छात्र पढ़ रहे हैं।

ज) बच्चे खेल रहे हैं।

बाल भारती पब्लिक स्कूल, पीतमपुरा
ब्रिज कोर्स - कक्षा तीसरी
विषय - पर्यायवाची

एक जैसे अर्थ बताएँ
पर्यायवाची शब्द कहलाएँ

उदाहरण :- आकाश में तारे टिमटिमा रहे हैं।
आसमान में तारे टिमटिमा रहे हैं।
गगन में तारे टिमटिमा रहे हैं।

आकाश, आसमान, गगन शब्द एक ही अर्थ बताते हैं, यह पर्यायवाची है।

प्र०) खाली स्थानों में उचित पर्यायवाची भरें :-

क) ईश्वर - भगवान, _____
ख) पेड़ - _____, तरु
ग) आँख - नेत्र, _____
घ) उपवन - _____, बगीचा
ङ) रात - रात्रि, _____
च) सूरज - _____, रवि
छ) जल - पानी, _____
ज) फूल - _____, सुमन
झ) चंद्रमा - चाँद, _____

बाल भारती पब्लिक स्कूल, पीतमपुरा

ब्रिज कोर्स - कक्षा तीसरी क्रमांक संज्ञा - (5)

सर्वनाम तथा विलोम

सबके नाम के स्थान
पर आऊँ,
सर्वनाम मैं कहलाऊँ

नाम शब्दों (संज्ञा) के स्थान पर प्रयोग किए जाने वाले शब्द सर्वनाम कहलाते हैं।

कुछ सर्वनाम शब्द :- मैं मेरा हम हमारा
तुम तुम्हारा आप आपका
उसे उनका उसको उन्हें
कौन कोई कुछ आदि

1) सही उत्तर पर सही (✓) का निशान लगाएँ -

क) संज्ञा के स्थान पर प्रयोग किए जाने वाले शब्द क्या कहलाते हैं?

संज्ञा ☐ सर्वनाम ☐ विशेषण ☐

ख) 'तुमने पाठ याद कर लिया ?' इस वाक्य में सर्वनाम शब्द है -

तुमने ☐ याद ☐ पाठ ☐

ग) '_____ अपना काम पूरा करूँगा।' इस वाक्य के

के लिए उचित सर्वनाम है -

मैं ☐ उसे ☐ तुम ☐

प्र२) निम्नलिखित वाक्यों में सर्वनाम रेखांकित करिए-

क) मैं विद्यालय जाता हूँ।
ख) हम खेलने जाएँगे।
ग) तुम कहाँ जा रहे हो?
घ) यह पुस्तक किसकी है?

विलोम शब्द

उल्टे अर्थ बताते हैं, विलोम शब्द कहलाते हैं।

{शब्द}	{विलोम}	{शब्द}	{विलोम}
अच्छा	बुरा	सुख	दुख
दिन	___	हल्का	___
अमीर	___	एक	___
सच्चा	___	लाभ	___
मित्र	___	आकाश	___
वीर	___	सत्य	___
प्रश्न	___	कच्चा	___
नया	___	अँधेरा	___

BAL BHARATI PUBLIC SCHOOL, KITAMPURA, DELHI
CLASS : 3
WORKSHEET NO. I

Nouns

A *noun* names a person, place, or thing.

Directions: Look for the underlined noun in each sentence. Tell if the noun is a person, place, or thing.

1. The <u>museum</u> is closed on Sunday. **place**
2. The <u>car</u> was parked in front of the house. _____
3. She was trying to catch the <u>ball.</u> _____
4. I could not see the <u>boy</u> in the crowd. _____
5. Chips are my favorite <u>snack</u>. _____
6. I checked out two books from the <u>library</u>. _____
7. My <u>teacher</u> is very nice to the class. _____
8. We watched the last <u>leaf</u> fall. _____
9. He left his backpack at the <u>school</u>. _____
10. The <u>doctor</u> gave me a sucker. _____

Name_____

Nouns

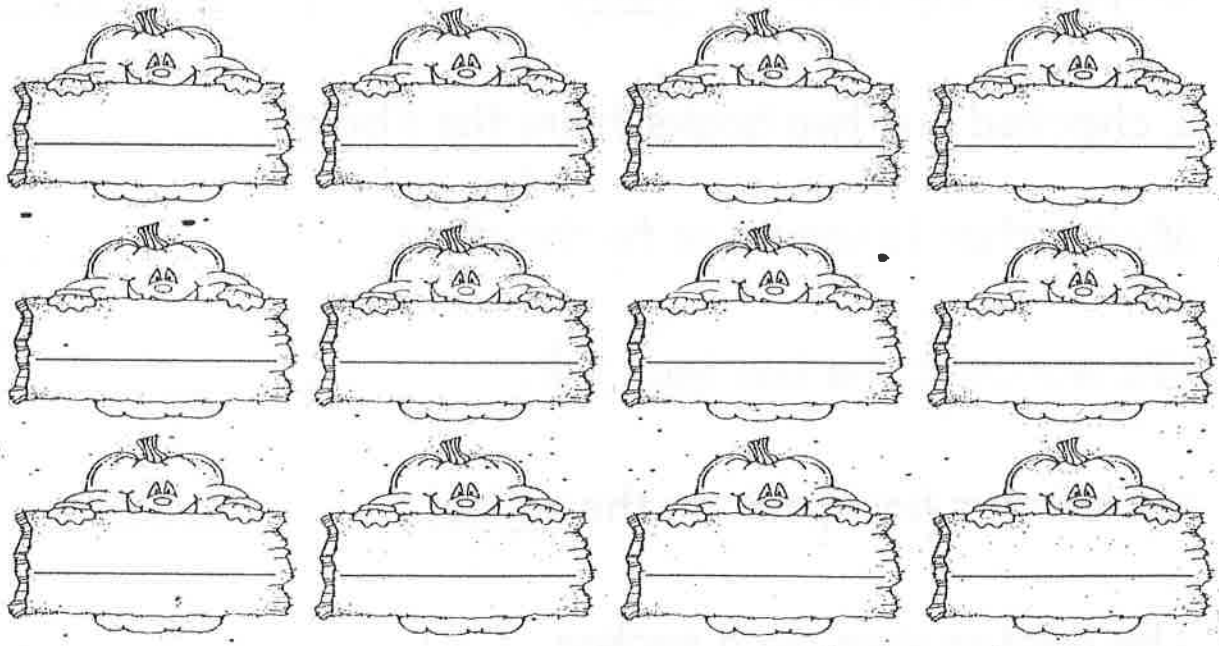

Graphics/fonts copyright DJ Inkers. www.djinkers.com

Directions: Underline the nouns in the sentences below. Write the nouns on a pumpkin and color it.

1. The girl was wearing a scary costume.
2. A black cat ran across the street.
3. The boy had a lot of candy.
4. My mom bought a pumpkin to carve.
5. Our street had a haunted house.
6. My brother thought the party was fun.

BAL BHARATI PUBLIC SCHOOL, PITAMPURA DELHI
CLASS : 3 WORKSHEET NO II

Collective Nouns for Things

Collective nouns are groups of people, things, or places.

a stick of butter

Direction: Match the collective noun to the noun it goes with.

1. a bowl of •	• coins
2. a collection of •	• pizza
3. a bold of •	• hay
4. a bouquet of •	• rice
5. a slice of •	• lightning
6. a bale of •	• flowers

7. a chest of •	• stairs
8. a cloud of •	• bread
9. a stack of •	• drawers
10. a flight of •	• papers
11. a tube of •	• dust
12. a loaf of •	• toothpaste

Name

Singular and Plural Nouns

A singular noun names one person, place, or thing. A plural noun names more than one person, place, or thing. Add -s to form the plural of most nouns.

A. Each sentence has an underlined noun. On the line, write *S* if it is a singular noun. Write *P* if it is a plural noun.

1. She has a new baby. _____
2. It is very cute. _____
3. She has small fingers. _____
4. She drinks from a bottle. _____
5. I can tell my friends all about it. _____

B. Read each sentence. Underline the singular noun. Circle the plural noun.

1. The baby has two sisters.
2. The nightgown has pockets.
3. Her hand has tiny fingers.
4. My parents have a baby.
5. The family has three girls.

C. Complete the chart. Write the singular or plural of each noun.

Singular	Plural
fence	
	trains
gate	
	cows

CLASS - III

SUBJECT - ENGLISH WORKSHEET NO. III

My best friend, Lucy

1.

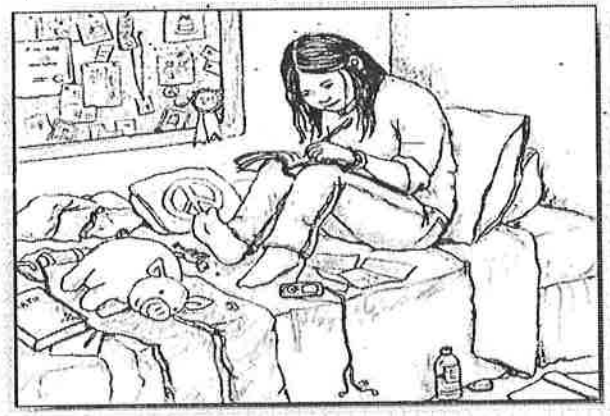

Complete the passage with the verbs in brackets. Use the Present Simple.

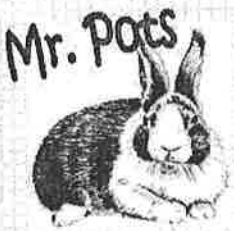

I [0] am (be) Nadia and the girl in the photo is Lucy Chapman. She [1] _____ (be) 13 years old and she [2] _____ (be) my best friend. She [3] _____ (live) next to me and we [4] _____ (go) to school together every day. We always [5] _____ (do) homework in her house because I [6] _____ (have) two little brothers and they [7] _____ (be) very noisy.

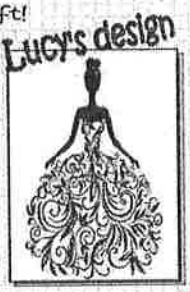

We [8] _____ (love) animals but I [9] _____ (not have) any pets because mum [10] _____ (hate) them. Lucy [11] _____ (have) one rabbit. His name [12] _____ (be) Mr. Pots. Mr. Pots [13] _____ (live) in Lucy's shed and he [14] _____ (eat) carrots and apples. We usually [15] _____ (play) with him in the afternoons. It [16] _____ (be) so cute and soft!

My friend Lucy [17] _____ (like) painting and drawing. She [18] _____ (want) to be a famous fashion designer when she [19] _____ (grow) up. She also [20] _____ (love) maths and [21] _____ (enjoy) listening to music. She [22] _____ (collect) pins, drawings and postcards. She [23] _____ (not tidy) very often so her room [24] _____ (be) always a mess!

2. Are these sentences true or false?

1) Lucy goes to school alone.
   True / False
2) Mr. Pots eats vegetables and fruit.
   True / False
3) Lucy's favourite subject is Music.
   True / False
4) Lucy does her homework every day.
   True / False

iSLCollective.com

3. Answer these questions about Lucy.

1) Where do Lucy and Nadia do their homework?
   _____
2) Where does Lucy's pet live?
   _____
3) What job does Lucy want to be?
   _____
4) What are Lucy's hobbies?
   _____

BAL BHARATI PUBLIC SCHOOL, PITAMPURA, DELHI – 110034

English Class III

Topic – Prepositions

WORKSHEET NO: IV

- Words that show a relation between a nun and another noun or pronoun in a sentence are called prepositions:

  For eg:

  i) The book is **on** the desk.

  ii) Saina is sitting **beside** Umesh.

  iii) Please give this book **to** Aakash.

- There are three kinds of prepositions:
  - Preposition of Time **(on, at, in, by, until, till)**
  - Preposition of Place **(on, at, in, in front of, beside, over)**
  - Preposition of Direction **(after, down, into, along, at, on to, out of, towards, up)**

Q1. Choose the correct preposition:

a) Tom is running _____ (with / after) his dog.

b) Sahil is walking _____ (above / along) the seashore.

c) Pour the water _____ (in / into) the jug.

d) The boy stands _____ (between / among) the two tables.

e) I am fond _____ (of / off) ice creams.

f) We took shelter _____ (in / under) the tree.

g) They rowed the boat _____ (over / across) the lake.

h) He was standing _____ (behind / below) the wall.

i) This shop is in _____ (front of / back) my house.

j) The ball was rolling _____ (down / up) the hill.

Q2.

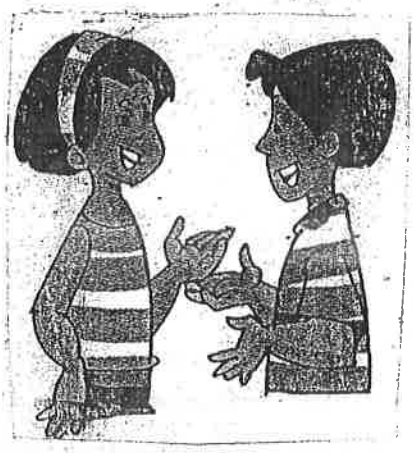

Complete the given blanks with suitable prepositions:

a) I am sorry _____ the delay.

b) He comes _____ a poor family.

c) She lives _____ New Delhi.

d) Take _____ your coat.

e) Meet me _____ 2 pm.

f) Priyanka bought a dress _____ herself.

g) They are afraid _____ lizards.

h) He was _____ the bed all day.

i) There is a bridge _____ the river.

j) Put that thread _____ the needle.

Q3.

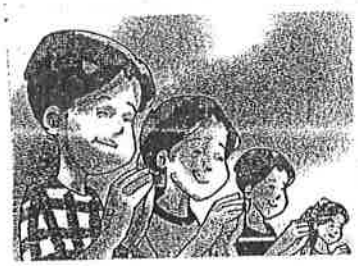

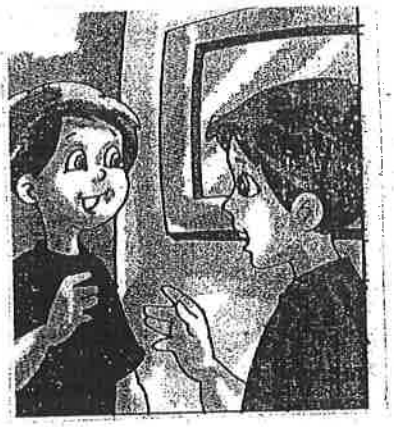

Complete the dialogue with the help of suitable prepositions:

Atul – Where are you going Kapil?

Kapil – I am going _____ the market.

Atul – What will you buy _____ the market?

Kapil – I will buy a pair _____ jeans _____ my younger sister.

Atul - What is the name _____ your sister?

Kapil – My sister's name is Archana. She studies _____ class IV. She is fond _____ dancing.

She is very good _____ studies.

Atul – Convey my greetings _____ your sister.

Kapil – I will, but she doesn't talk _____ strangers.

BAL BHARATI PUBLIC SCHOOL, PITAMPURA, DELHI

CLASS: 3

WORKSHEET: V

TOPIC: TENSES

Q-1. Underline the verb in the given sentences and state the tense:

a) I met my best friend yesterday. _____

b) Ramesh bought a new cycle last week. _____

c) The teachers will meet our parents next Saturday. _____

d) Mira and Veena play in the park every evening. _____

e) Naisha will give me her books tomorrow. _____

f) The Sharmas visit their grandchildren quite often. _____

g) My mother cooks tasty food. _____

h) Anushka and Priaynka went to the mall yesterday. _____

i) We will go for a picnic next Sunday. _____

j) The team played well and won the match. _____

k) The dog barked at the stranger. _____

l) The students of this class will participate in the competition. _____

m) Ms. Sharma teaches us Maths. _____

n) The police caught the thief last night. _____

o) All of my friends will arrive here on Sunday. _____

p) It rained heavily last week. _____

q) The naughty boys broke the window of Mr. Gupta's house. _____

Q-4. Rewrite the following sentences using appropriate punctuation marks, wherever required.

a) will you help me

_____

b) delhi the capital of india stands on the banks of river yamuna

_____

c) mrs jindal knows english hindi urdu Bengali tamil and Punjabi

_____

d) how beautiful she is looking today

_____

e) should I stay or leave

_____

f) where do you want to go meera

_____

g) she had a banana an apple a sandwich and a cup of coffee for breakfast

_____

h) wow what an amazing performance

_____

i) whom do you want to meet sir

_____

j) what an interesting story

_____

Q-5. Fill in the blanks with suitable articles (a, an, the or X)

a) Jenny bought ____ egg sandwich and _____ bottle of juice. _____ sandwich was stale but _____ juice was delicious.

b) They are planning to shift to _____ new house. _____ house is near _____ National Highway.

c) He injured his _____ left eye in ____ accident.

d) I saw _____ boy in _____ park yesterday. _____ boy was crying for his mother. I asked _____ boy about his _____ mother. He told me that he was walking with his mother when he noticed some _____ beautiful flowers and got separated from _____ his mother.

BAL BHARATI PUBLIC SCHOOL, PITAMPURA, DELHI

CLASS : 3

Worksheet No. VI

TOPIC : **Comprehension**

Read the given passage carefully:

We must take proper care of our hair. Healthy hair looks beautiful and makes us feel good. It is important to keep our hair clean by washing it regularly with soap or shampoo. This removes the dirt and dust and prevents scalp infections. For healthy hair, we must eat a balanced diet, which provides nourishment to our hair and skin. We should eat lots of green leafy vegetables, fresh fruits and cereals. Consumption of amla juice, ashgourd juice, pumpkin and coconut water enhances hair growth. Vitamin B6 available in cereals and egg yolk helps to prevent dandruff. Vitamin B12 helps to prevent hair loss and can be found in fish, eggs, chicken and milk. We should avoid the intake of maida (fine flour) and deep fried dishes, sweets made of white sugar, soft drinks, tea and coffee. If we follow a healthy regime of yoga and breathing exercises, we can enjoy healthy hair for a long time as it slows down the process of greying and ageing.

A) Answer the following questions:

1) What role does shampoo play in hair hygiene?

Ans. _____

_____

2) Which substances help in enhancing hair growth?

Ans. _____

_____

3) Which food stuffs should be avoided for healthy hair?

Ans. _____

_____

B) Complete the following sentences:

1) It is important to keep our hair clean because

_____

2) A balanced diet provides _____

3) Fish, _____, chicken and _____ are a rich source of _____

4) Yoga and breathing exercises keep our hair healthy for long by _____

C) Write T for true and F for false statements:

1) Hair can be cleaned by washing it with shampoo only. _____

2) Vitamin B6 prevents hair loss. _____

3) Green leafy vegetables, fruits and cereals give nourishment to our hair and skin. _____

4) A person losing hair should take more of vitamin B12 . _____

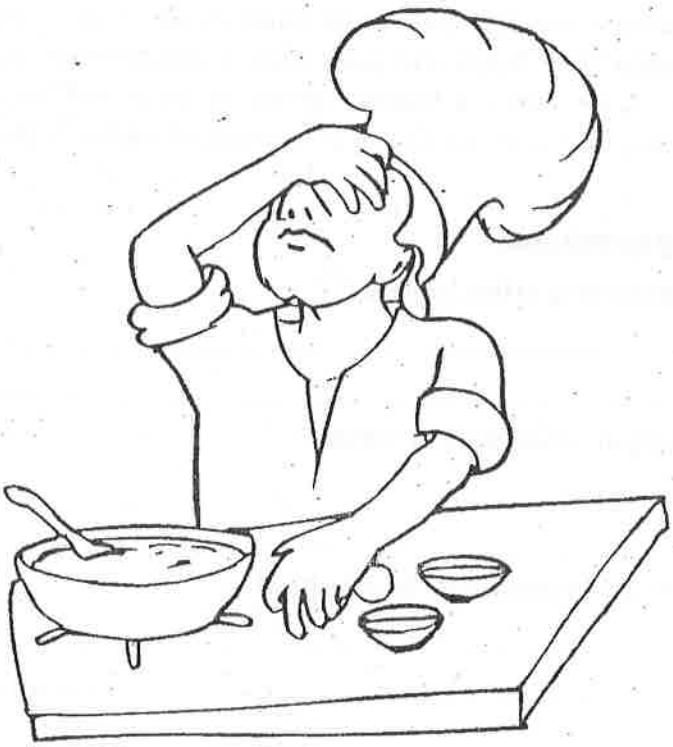

Directions: Write a story to go along with the picture.

_____
(title)

Written by: _____
(your name)

BAL BHARATI PUBLIC SCHOOL, PITAMPURA, DELHI

CLASS- 3 Worksheet 1 PLANTS EVS

NAME :- _____ CLASS:-_____ DATE:-_____ ROLL NO:-_____

Q.1. Fill in the blanks :-

a) _____ is used to make paper.

b) Rubber is obtained from the _____ of a tree.

c) _____ are the world's tallest trees.

d) At night plants take in _____ and give out _____.

Q.2.

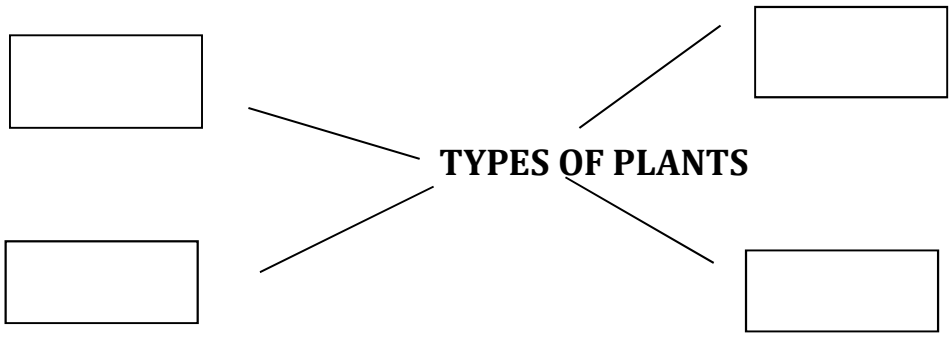

Complete the following .

Q.3 Match the following .

A	B
a) Climbers	1) Shrub
b) Creeper	2) Aquatic plant
c) Duckweed	3) Perfume
d) Hibiscus	4) Pumpkin
e) Jasmine	5) Medicine
f) Tulsi	6) Pea

Q 4. Give two examples for each of the following .

a) Creepers _____ , _____

b) Aquatic plants _____ , _____

c) Desert plants _____ , _____

d) Plants used to make dye _____, _____

e) Flowers used to make perfume _____ , _____

Q 5.

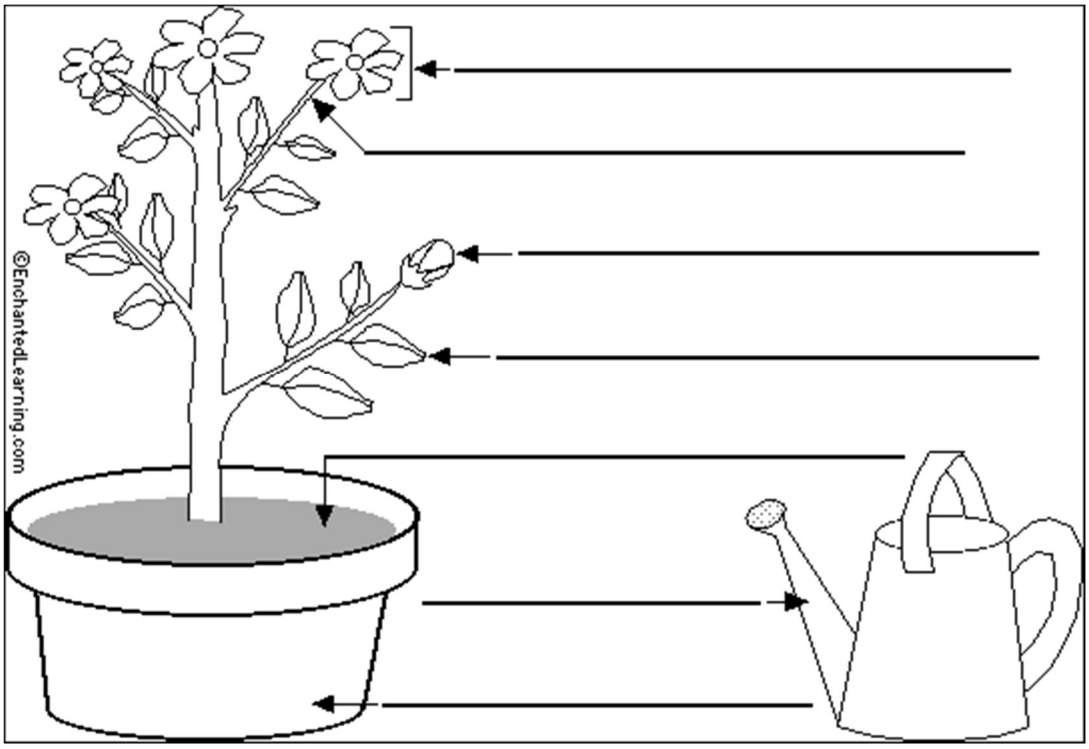

Label the parts of a plant .

Q 6

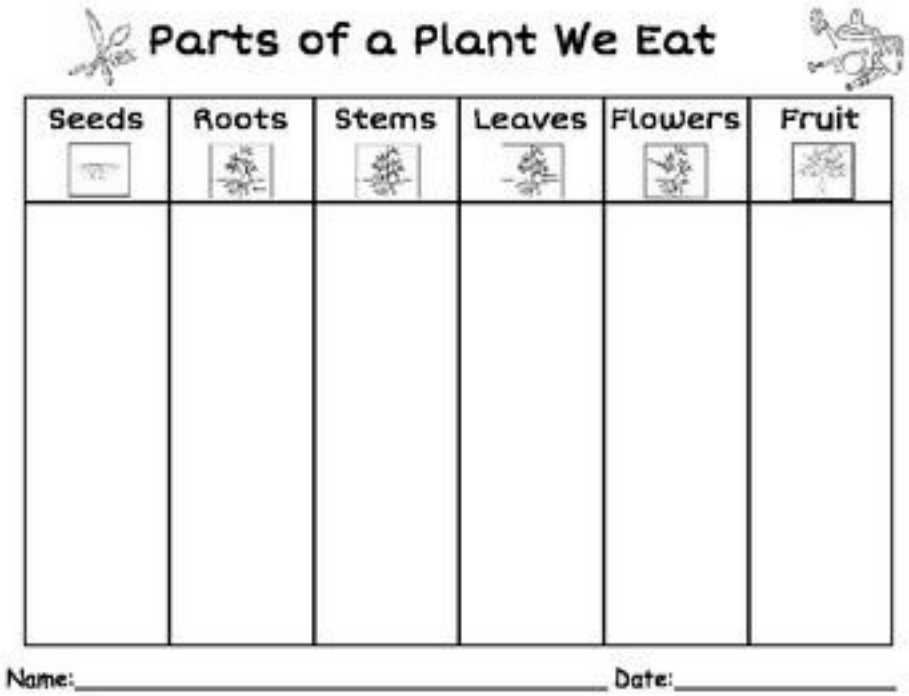

.We eat various parts of the plants . Identify them and write it in the table given below .

Parts of a Plant We Eat

Seeds	Roots	Stems	Leaves	Flowers	Fruit

Name:_____ Date:_____

BAL BHARATI PUBLIC SCHOOL, PITAMPURA, DELHI

CLASS- 3 Worksheet 2 SOURCES OF FOOD E.V.S

NAME :- _____ CLASS:-_____ DATE:-_____ ROLL NO:- _____

Q.1. Fill in the blanks :-

a) Vegetables and fruits have _____ and _____ in them.

b) Cooking makes the food _____ and _____.

c) Eggs are a rich source of _____.

d) In roasting food is cooked over _____.

e) The type of fuel used in a chullah is _____ and _____.

Q.2. Complete the following sentences :-

a) Cereals give us energy to do our daily chores because

_____

_____

b) Pulses are essential for growing children because

_____

_____

c) We should eat atleast one meal of the day together as a family because

_____

_____

Q.3 Match the following .

A	B
a) Cake	1) Goat
b) Tulsi	2) Sunlight
c) Meat	3) Boiling
d) Idli	4) Medicinal value
e) Solar cooker	5) Baking

Q 4. True / False

a) Neem and Tulsi are useful because they arfe rich in proteins. _____

b) Steaming is done in a steamer or a pressure cooker. _____

c) Milk is boiled but without adding water. _____

d) We get sugar from the stem of sugar cane. _____

Q 5 . Write two differences between Vegetarians and Non-vegetarians.

_____

_____

_____

_____

_____

Q 6

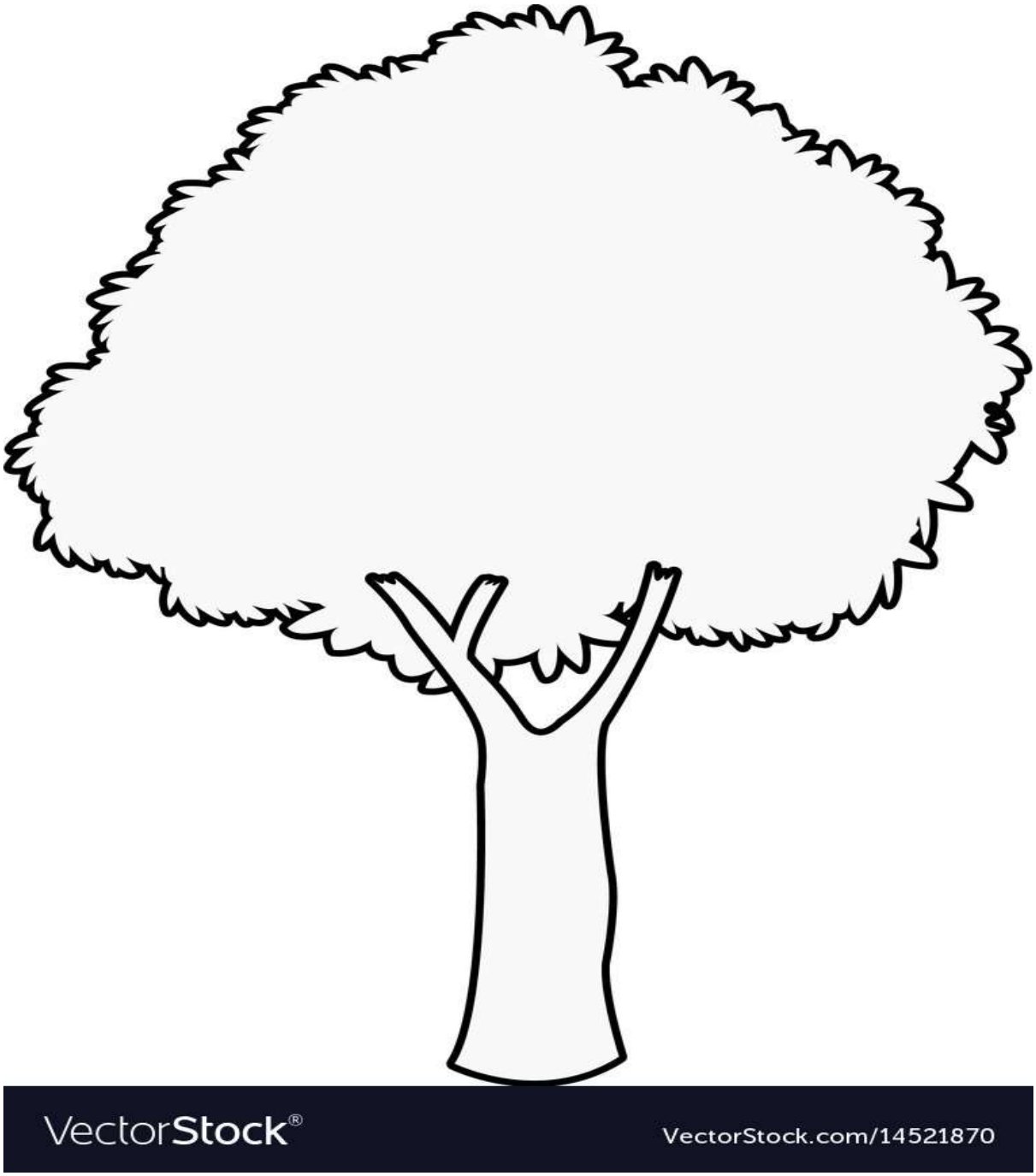

. Make a collage to depict the different things that we obtain from plants. (you may paste things and pictures of cereals , paper , rubber , wood , medicines , perfumes etc)

BAL BHARATI PUBLIC SCHOOL, PITAMPURA, DELHI

CLASS-3 Worksheet 3 **EVS**

BIRDS , TRAVELLING TO PLACES

NAME :- _____ CLASS:-_____ DATE:-_____ ROLL NO:-_____

Q.1. Fill in the blanks :-

a) The wings of a bird are attached to a strong muscle called the _____.

b) Most people in the city use _____ and _____.

c) Birds usually communicate with two kinds of sounds _____ and _____.

d) Early man travelled on _____.

Q.2. Write TRUE or FALSE .

a) Migratory birds visit new places every season in search of food . _____

b) Feathers help the birds to fly and keep them warm . _____

c) People travel to reach to their place of work ._____

d) CNG stand for compressed natural gas ._____

e) Ferry carries people over long distances on water ._____

Q.3 Complete the following chart :-

METHODS OF COOKING

1) 4)

2) 5)

3) 6)

Q 4. Give two examples for each of the following :-

a) Birds that fly high in the sky _____, _____

b) Types of air transport _____ , _____

c) Birds that fly at low heights _____ , _____

d) Special means of transport _____ , _____

Q 6. Draw a well labelled diagram of a bird.

Q7. Draw the following utensils that are commonly used for cooking .

Griddle **Frying pan**

BAL BHARATI PUBLIC SCHOOL, PITAMPURA, DELHI

CLASS- 3 Worksheet 4 ANIMALS AROUND US EVS

NAME :- _____ CLASS:-_____ DATE:-_____

Q.1. Fill in the blanks :-

a) Some animals like frogs, _____ and _____have webbed feet that help them to swim.

b) A monkey uses its long tail to _____ from one branch to another.

c) The thick tail of a _____ helps it to maintain its balance.

d) Fish move with the help of _____ and _____.

e) Snakes and earthworms _____ on the ground.

f) Animals like vultures and hyenas eat dead and _____.

Q.2. Give 2 examples for each of the following:-

a) Herbivores _____, _____

b) Carnivores _____, _____

c) Omnivores _____, _____

d) Scavengers_____, _____

e) Animals with legs _____, _____

Q.3 Match the following .

A	B
a) Omnivore	1) Swim
b) Webbed feet	2) 6 legs
c) Squirrel	3) Crawl
d) Mosquito	4) Herbivore
e) Caterpillar	5) Sparrow

Q 4**. Complete the following sentences**

a) Cows and buffaloes have thin long tails that help them to _____.

b) Most aquatic animals like fish use to _____.

c) Birds have 2 legs which help them to _____.

Q5 . Its your summer break and you went on a jungle safari with your family . Depict a jungle scene and draw any seven animals(in the box given below) that you saw there . Also write whether they are carnivore , omnivore or herbivore .

BAL BHARATI PUBLIC SCHOOL, PITAMPURA, DELHI

CLASS- 3 Worksheet 5 WATER EVS

NAME :- _____ CLASS:-_____ DATE:-_____

Q.1. Fill in the blanks :-

a) Bathing in dirty water can cause _____.

b) Plants take in water from the soil through their _____.

c) About _____of the Earth is covered with water.

d) Only about ____% of water is fit for drinking.

e) Underground water can be drawn out by _____ and _____.

Q.2. With the help of a diagram show ' Rain Water Harvesting '

Q.3 Write true or false

a) Human activities pollute water

_____

b) Water has a definite shape.

_____

c) Rain water is the main source of water on Earth.

_____

d) Water pipes and drainage pipes should not be laid side by side.

_____

e) There is no shortage of water on Earth.

_____

Q.4 Identify any 2 of the following :_

a) Diseases caused by dirty water

i) _____ ii) _____

b) Materials used to make vessels/utensils

i) _____ ii) _____

Q.5 Draw a well labelled diagram of water cycle.